ANSWERS

Types of Quadrilaterals

Task 1

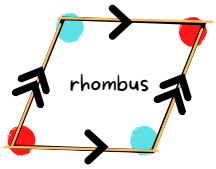

All sides equal length
Opposite sides are parallel
No right-angles
Opposite angles are equal in size

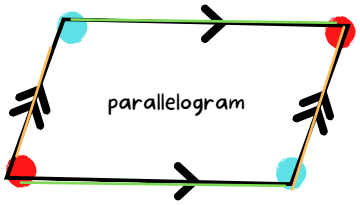

Opposite sides are equal in length
Opposite sides are parallel
No right-angles
Opposite angles are equal in size

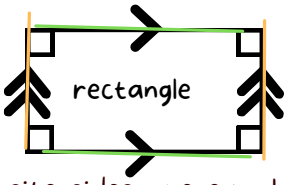

Opposite sides are equal in length
Opposite sides are parallel
4 right angles

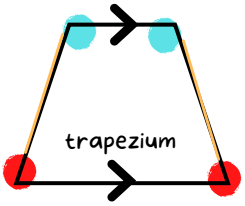

One pair of parallel sides

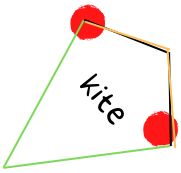

Two pairs of equal adjacent sides

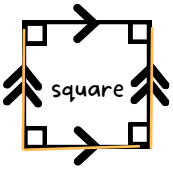

All sides equal length
4 right-angles

Task 2

See above.